All About Number 8
Number Formation Activity

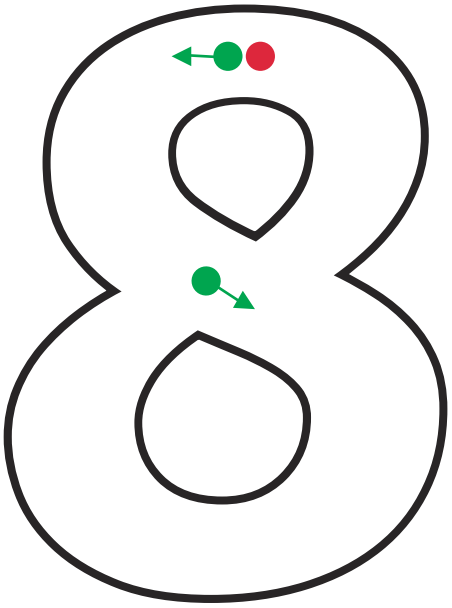

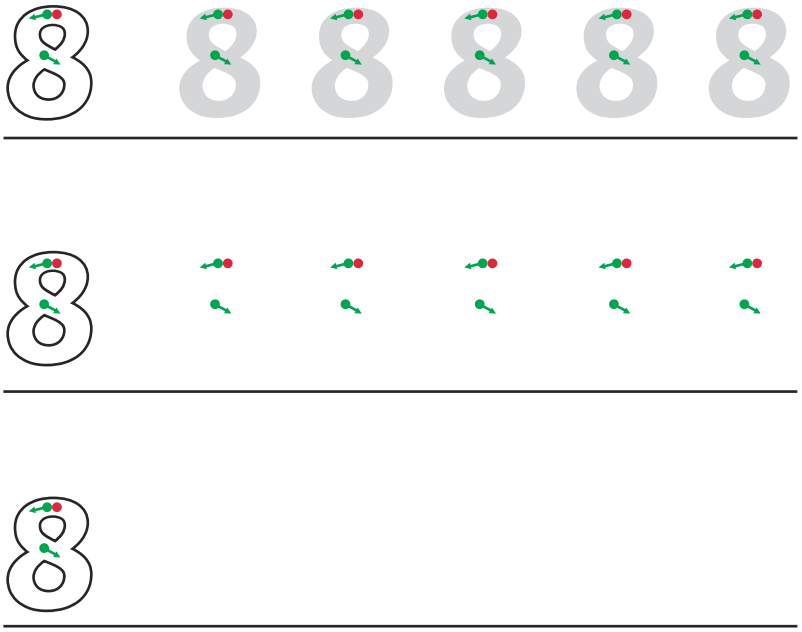

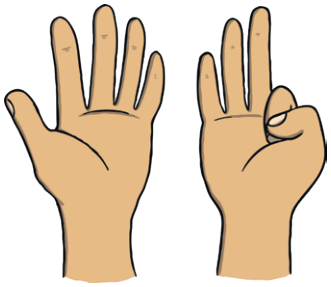

How many fingers are being shown?

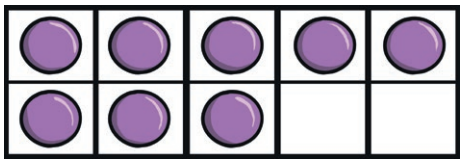

How many counters are in the ten-frame?

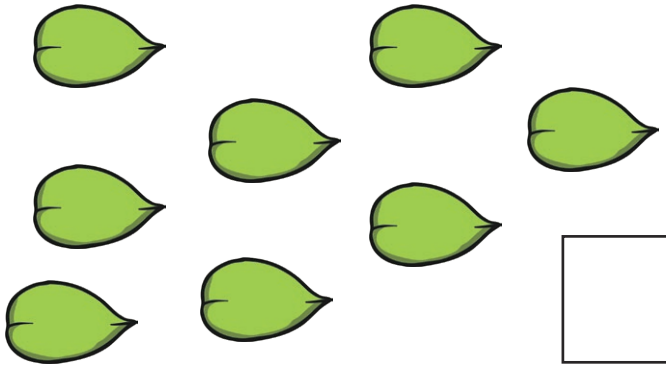

How many leaves can you see?

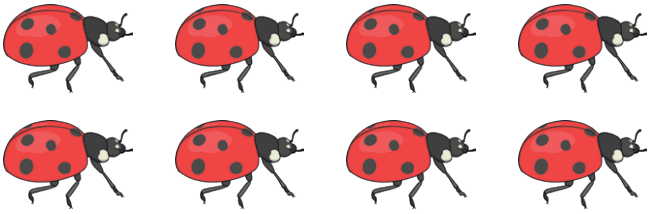

How many ladybirds are there?