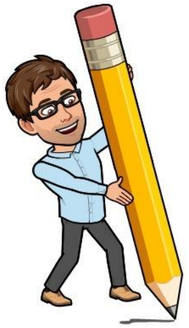

Step 1

Constructing a line graph

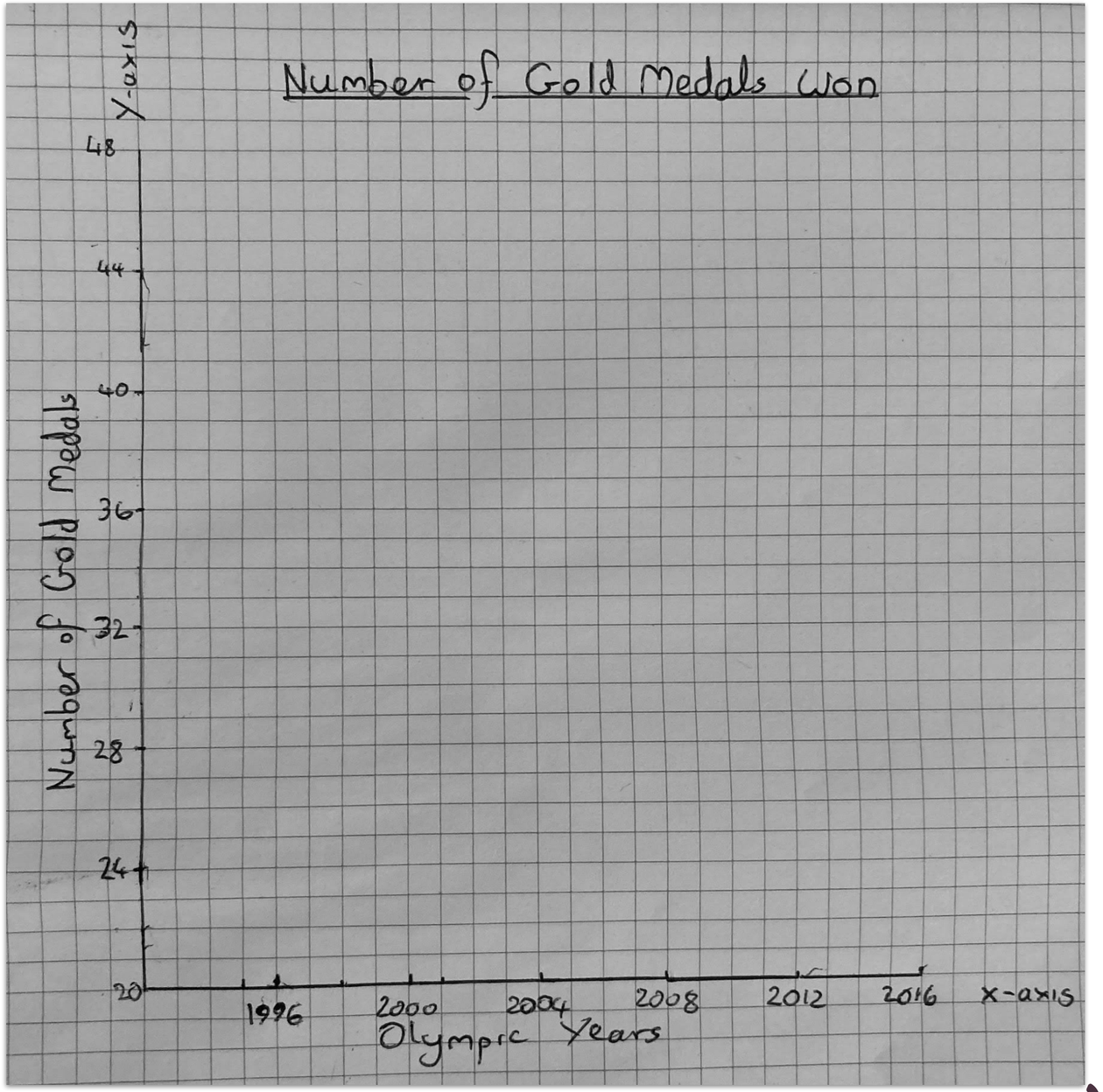

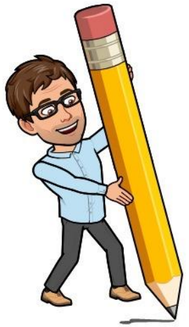

Olympic gold medals won by USA					
1996 Atlanta	2000 Sydney	2004 Athens	2008 Beijing	2012 London	2016 Rio
44	28	32	48	38	26

Step 2

Plot the points!

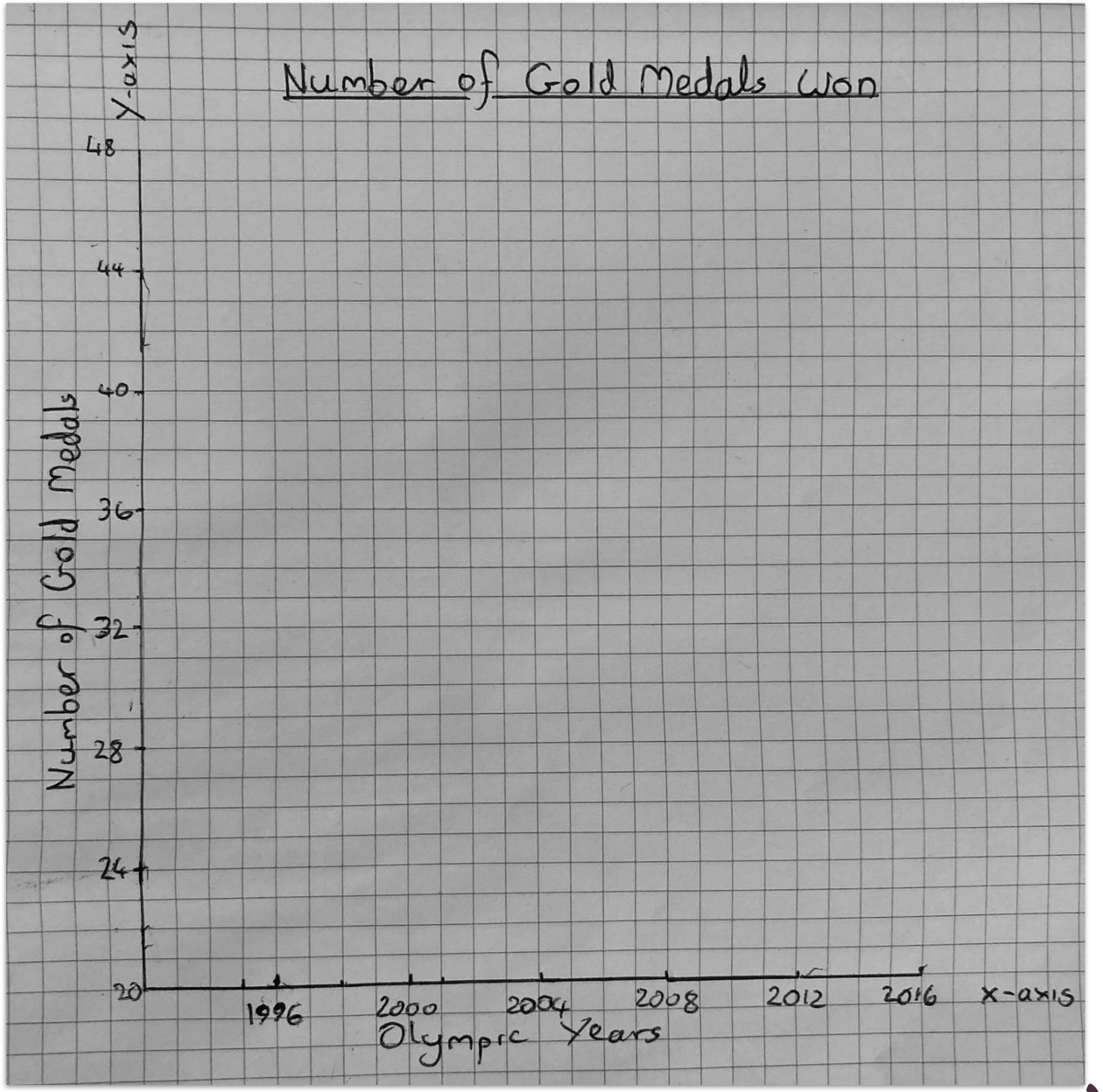

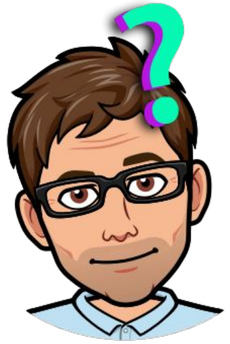

Olympic gold medals won by USA					
1996 Atlanta	2000 Sydney	2004 Athens	2008 Beijing	2012 London	2016 Rio
44	28	32	48	38	26

Step 3

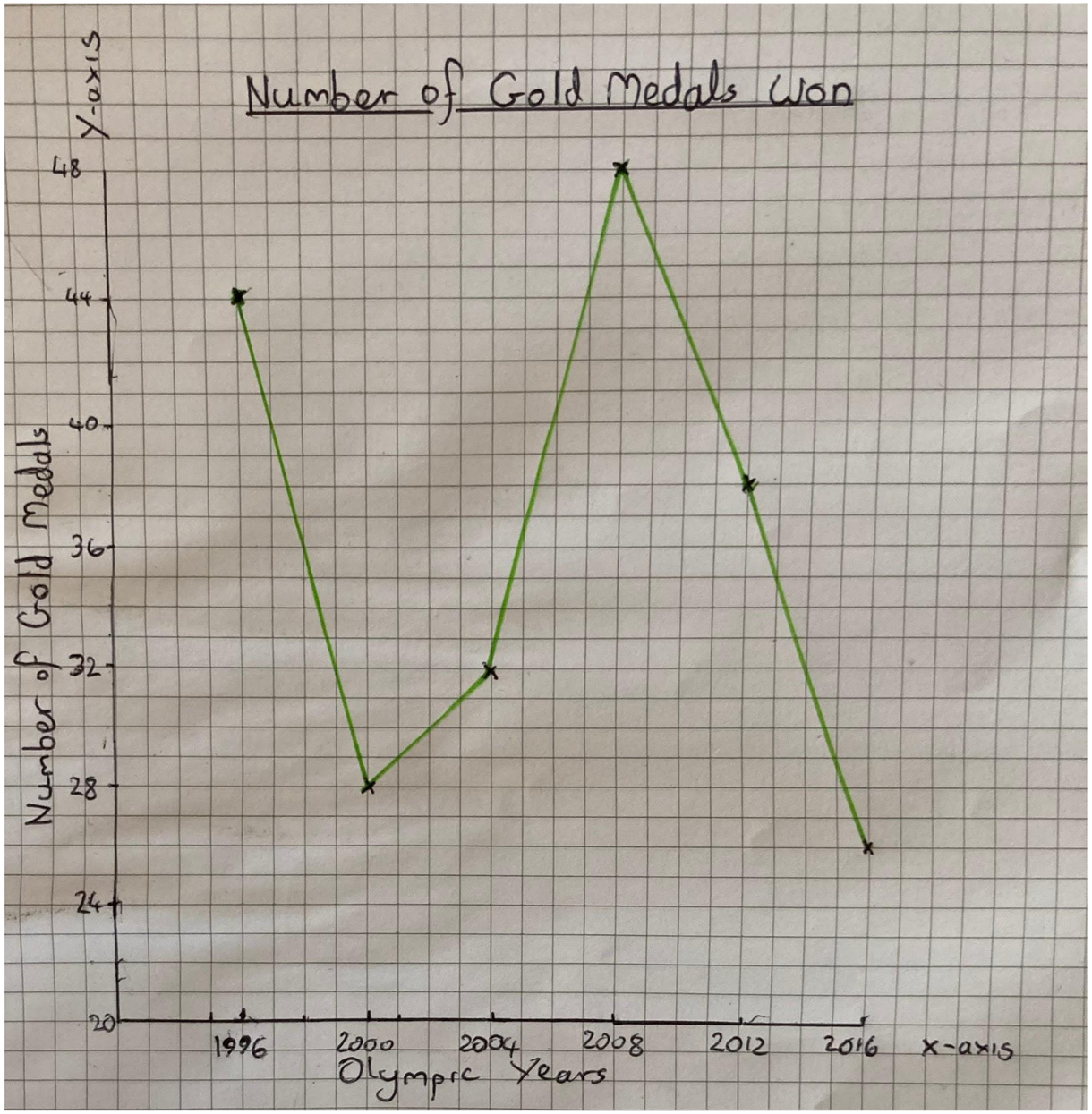

What questions can we ask?

What statements can we make?

Olympic gold medals won by USA					
1996 Atlanta	2000 Sydney	2004 Athens	2008 Beijing	2012 London	2016 Rio
44	28	32	48	38	26

1. **Construct a line graph with all required features.**
2. **Present the data on your line graph from both tables below**
3. **Create four factual sentences which compare both sets of data**

Olympic medals won by Australia					
1996 Atlanta	2000 Sydney	2004 Athens	2008 Beijing	2012 London	2016 Rio
9	16	17	14	8	8

Olympic medals won by Team GB					
Atlanta 1996	Sydney 2000	Athens 2004	Beijing 2008	London 2012	Rio 2016
1	11	9	19	29	27

Olympic medals won by Australia					
1996 Atlanta	2000 Sydney	2004 Athens	2008 Beijing	2012 London	2016 Rio
9	16	17	14	8	8

Olympic medals won by Team GB					
Atlanta 1996	Sydney 2000	Athens 2004	Beijing 2008	London 2012	Rio 2016
1	11	9	19	29	27

Challenge Slide

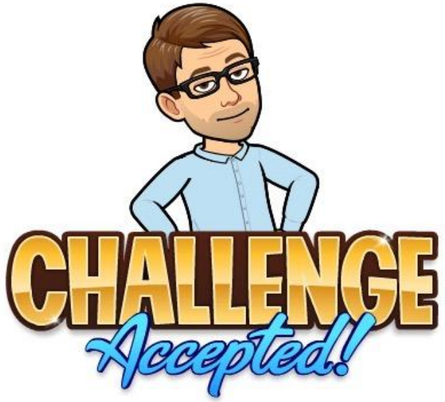

Don’t forget to pause the video if you want to have a go!

Olympic medals won by Australia					
1996 Atlanta	2000 Sydney	2004 Athens	2008 Beijing	2012 London	2016 Rio
9	16	17	14	8	8

Olympic medals won by Team GB					
Atlanta 1996	Sydney 2000	Athens 2004	Beijing 2008	London 2012	Rio 2016
1	11	9	19	29	27

1) **How many Gold Medals did both countries win altogether?**

2) **What was the range of gold medals for both countries?**

3) **Which year was the most successful and least successful for both countries combined?**